

????????????????


??????????



A 10x10 grid of squares. The grid is composed of 10 rows and 10 columns. The squares are arranged in a regular pattern. The following squares are shaded gray:




- Row 1: Columns 1 through 5.
- Row 2: Columns 1 through 10.
- Row 3: Columns 1 through 2.
- Row 4: Columns 1 through 10.
- Row 5: Columns 1 through 10.
- Row 6: Columns 1 through 10.
- Row 7: Columns 1 through 10.
- Row 8: Columns 1 through 10.
- Row 9: Columns 1 through 5.


The total number of shaded squares is 5 + 10 + 2 + 10 + 10 + 10 + 10 + 10 + 5 = 74.


??????









??????????

Stock Card 

Store Layout 

--	--	--	--	--	--	--

Storage 

--	--	--	--	--	--	--

--	--	--	--

□□ .LG □□□□□□ □□□□□□□□□□□□□□□□



Logistic

????????????????????

????????????????????

1. GR


image-1657174887397.png

2.

3.

4. Stock Card

Loss Prevention



1



GR



GR1-F05



(GR)



2



GR1-F05



1





WH3-F02	<div><div><div></div><div></div></div> Check List</div> <div><div><div></div><div></div><div></div><div></div></div></div> <div><div><div></div><div></div><div></div><div></div></div></div>	<div><div><div></div><div></div><div></div><div></div><div></div></div></div> <div><div><div></div><div></div><div></div><div></div><div></div></div></div> <div><div><div></div><div></div><div></div><div></div><div></div></div></div> <div><div><div></div><div></div><div></div><div></div><div></div></div></div> <div><div><div></div><div></div><div></div><div></div><div></div></div></div> <div><div><div></div><div></div><div></div><div></div><div></div></div></div> <div><div><div></div><div></div><div></div><div></div><div></div></div></div> <div><div><div></div><div></div><div></div><div></div><div></div></div></div> <div><div><div></div><div></div></div></div>	<div><div><div></div><div></div><div></div><div></div><div></div></div></div> <div><div><div></div><div></div><div></div><div></div><div></div></div></div>	<div>6</div> <div><div><div></div><div></div><div></div><div></div><div></div></div></div>
---------	---	--	---	--